COMPARING FRACTION

Circle the fractions that are **GREATER**.

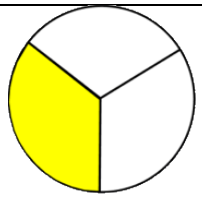 $\frac{1}{3}$	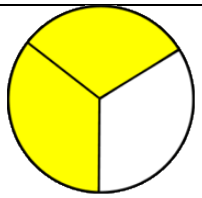 $\frac{2}{3}$	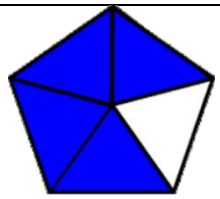 $\frac{4}{5}$	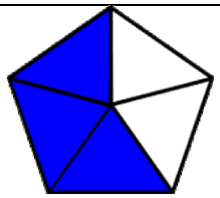 $\frac{3}{5}$
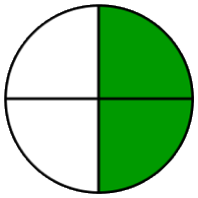 $\frac{2}{4}$	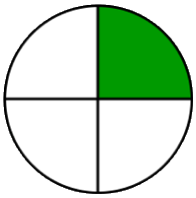 $\frac{1}{4}$	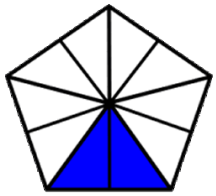 $\frac{2}{10}$	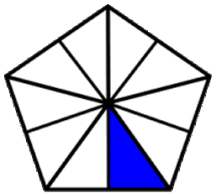 $\frac{1}{10}$

Circle the fractions that are **SMALLER**.

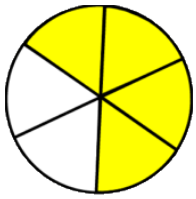 $\frac{4}{6}$	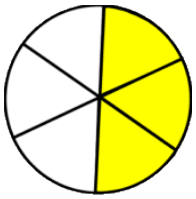 $\frac{3}{6}$	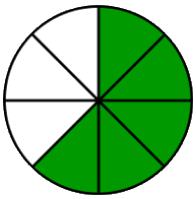 $\frac{5}{8}$	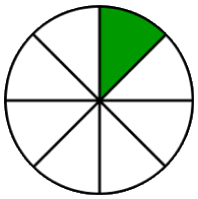 $\frac{1}{8}$
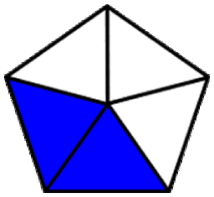 $\frac{2}{5}$	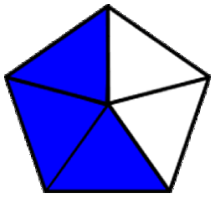 $\frac{3}{5}$	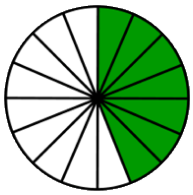 $\frac{7}{16}$	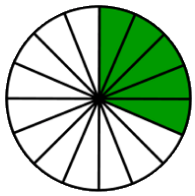 $\frac{5}{16}$

WTO Word Templates Online

Answers

Circle the fractions that are **GREATER**.

$\frac{1}{3}$	$\frac{2}{3}$	$\frac{4}{5}$	$\frac{3}{5}$
$\frac{2}{4}$	$\frac{1}{4}$	$\frac{2}{10}$	$\frac{1}{10}$

Circle the fractions that are **SMALLER**.

$\frac{4}{6}$	$\frac{3}{6}$	$\frac{5}{8}$	$\frac{1}{8}$
$\frac{2}{5}$	$\frac{3}{5}$	$\frac{7}{16}$	$\frac{5}{16}$